Types of Angles Worksheet

Look at these different angles:

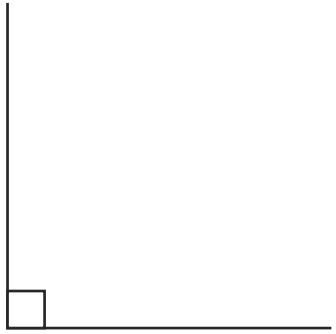

Right Angle - a square 90°.

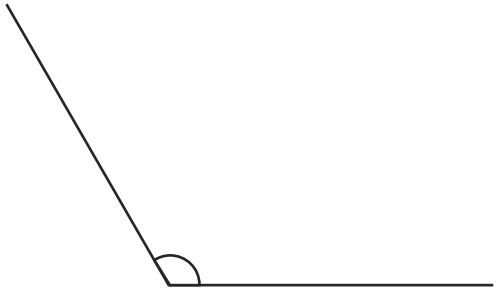

Obtuse Angle - is greater than a right angle but less than a straight line (as anything over 180° is a reflex angle).

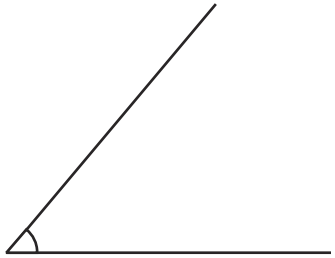

Acute Angle - is smaller than a right angle.

Write the type of angle:

1. 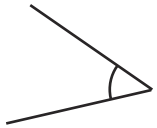

2. 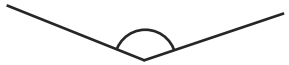

3. 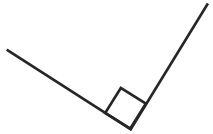

4. 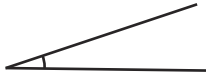

5. 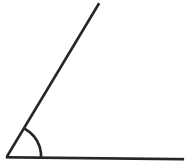

6. 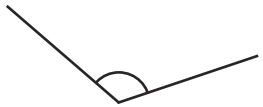

7. 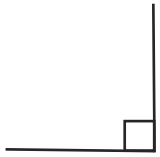

8. 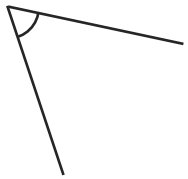