Find the area of each triangle.

1

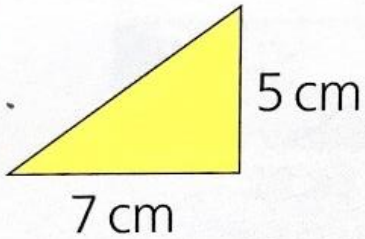


1. $\frac{1}{2}$ of $(7 \times 5) = \frac{35}{2}$

Area $= 17\frac{1}{2}\ cm^2$

2

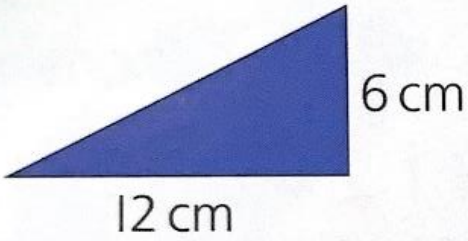


3

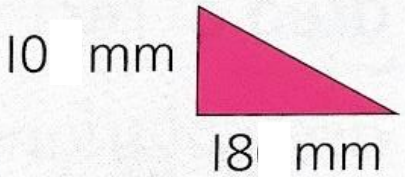


4

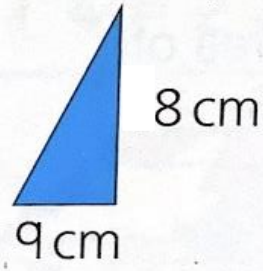


5

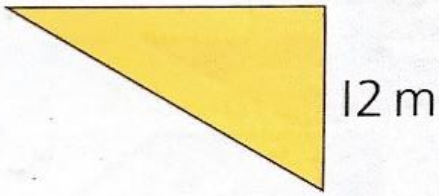


6

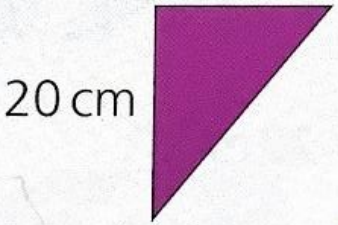


7

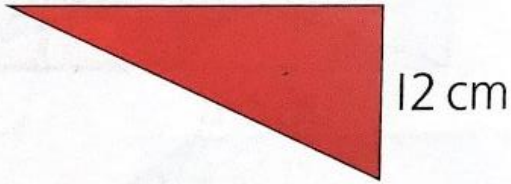


**1.**
**2.**
**3.**
**4.**

**5.**
**6.**
**7.**